1. Jug 2 contains 21ml more than jug 1.	
1	2
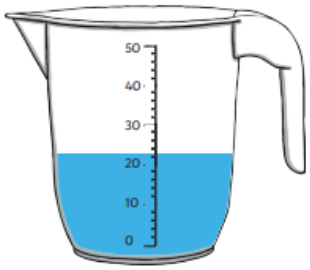	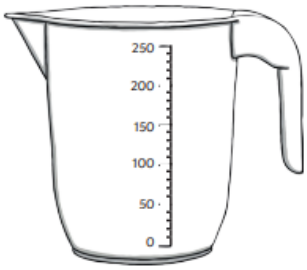
23ml	_____ml

2. Jug 2 contains 62ml less than jug 1.	
1	2
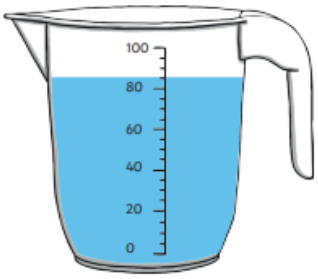	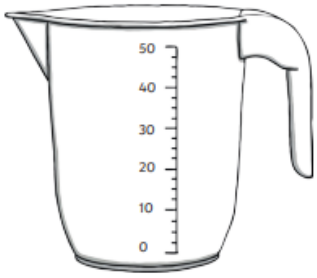
85ml	_____ml

3. Jug 2 contains 210ml more than jug 1.	
1	2
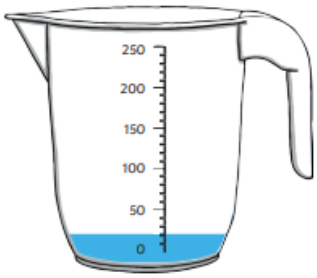	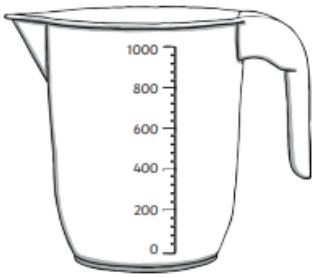
20ml	_____ml

4. Jug 2 contains 175ml more than jug 1.	
1	2
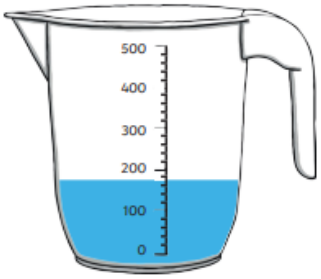	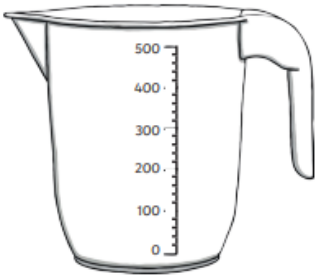
175ml	_____ml

5. Jug 2 contains 425ml less than jug 1.	
1	2
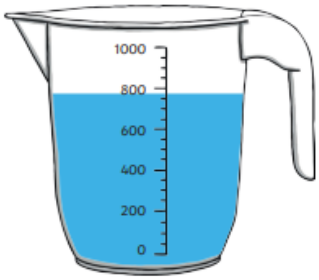	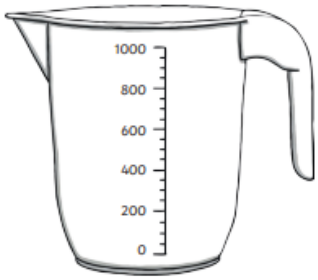
775ml	_____ml

6. Jug 2 contains 430ml more than jug 1.	
1	2
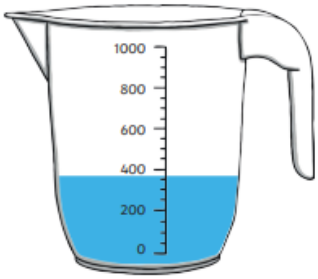	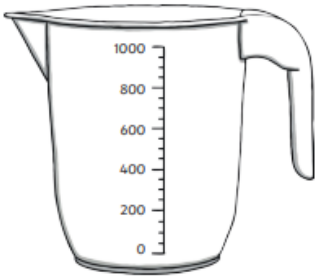
360ml	_____ml